FPC-10
4.3 – Graphing Stories

Given each of the graphs below, determine a short story that the graph may represent.

1.

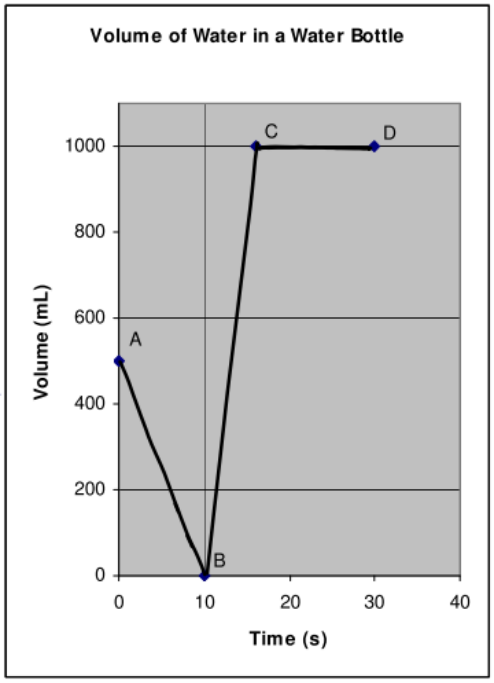

2.

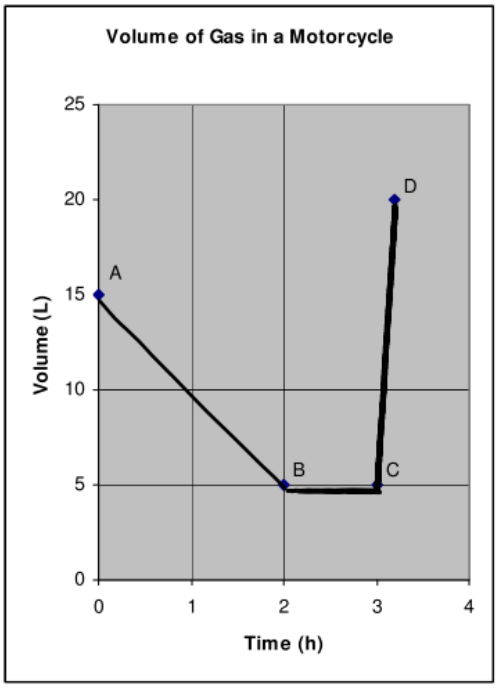

3.

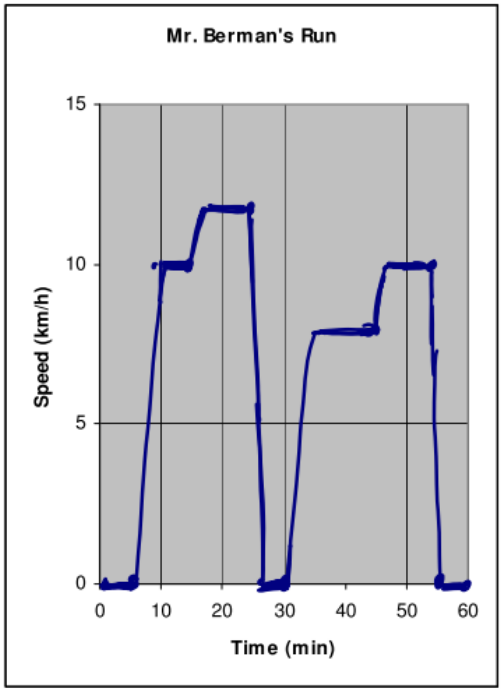

4. Create a graph of your own and a short story that represents the graph.